PRE-CALC SUMMER PREP WORK

Name: _____

This prep work should be completed, to the best of your ability, by the first day of school. Please note; all of the material in the prep work was covered in previous math classes, there are no excuses.

This prep work will be checked on the first day of class and will be collected on the second day of class. The prep work will count as your first TEST grade for the year.

Success in Pre-Calculus requires an understanding of:

1. Expressions & Equations
   - Simplifying
   - Solving
   - Factoring
2. Radical and Rational Exponents
3. Linear Equations
   - Graphing
   - Writing Equations
4. Systems of Equations
   - Graphing
   - Substitution
   - Elimination

Being able to complete these skills on both a Ti-84 Calculator and by hand is necessary for success in Pre-Calculus. The review has been designed to specifically target the skills listed above in order to help you become better prepared for Pre-Calculus.

SECTION 1: Expressions & Equations

Circle your final answer. All work must be shown! **CHOOSE 10 ON THIS PAGE.**

1. Simplify $-2x + 4y - 10 + x$	**2. Simplify** $4y + 6x - 3(x - 2y)$
3. Simplify $\frac{1}{2}(x-3)^2 - \frac{3}{2}$	**4. Simplify** $5(x^2 - 9x) - 2(3x + 4) + 7$
5. Simplify $2(x-3)(x+2)$	**6. Simplify** $(x+4)^2$
7. Simplify $(5x+8)(4x+1)$	**8. Solve** $\left\lvert 1 - \frac{3}{4}x \right\rvert + 2 = 4$
9. Solve $\lvert 5x + 11 \rvert = 9$	**10. Solve** $\frac{2x}{5} - x = \frac{x}{40} - \frac{9}{8}$
11. Solve $4(-3x+1) = -10(x-4) - 14x$	**12. Solve** $2x + 11 = 15 - 6x$

13. The formula for the volume of a cylinder is $V = \pi r^2 h$. Solve the equation for h. How tall is a cylindrical can with a radius 3 cm and volume 200 cm3 ?

CHOOSE 6 ON THIS PAGE.

14. Factor $x^2 - 121$	**15. Factor** $18x^2 - 2$
16. Factor $49 - 100x^2$	**17. Factor** $x^2 - 5x - 24$
18. Factor $2x^2 + 7x + 3$	**19. Factor** $3x^2 + 32x - 11$
20. Factor $6x^2 - 18x - 24$	**21. Factor** $5x^3 - 245x$
22. Factor $3x^3 + 12x^2 + 8x + 32$	**22. Factor** $12x^3 + 2x^2 - 30x - 5$

Solve the following equations. **CHOOSE 6 ON THIS PAGE.**

23. $5x^2 - 7x + 2 = 0$	**24.** $3x^2 = -12x - 2$
25. $4x^2 - 25 = 0$	**26.** $2x^2 - 4x - 8 = -x^2 + x$
27. $x^2 + 9x + 14 = 0$	**28.** $2x^2 - 3x = 8$
29. $x^2 - 6x + 8 = 0$	**30.** $10x^2 - 14x = 0$

SECTION 2: Radical & Rational Exponents

Circle your final answer. All work must be shown! **CHOOSE 2 FROM EACH SECTION.**

Simplify each of the following expressions as much as possible.

31. $(2f^5g^3)(-4f^2g^4)$	**32.** $\frac{6\mathrm{m}^4\mathrm{n}^{-3}}{8\mathrm{m}^{-2}\mathrm{n}^{-5}}$
33. $(3x^5y^6)^2$	**34.** $\left(\frac{6\mathrm{m}^4\mathrm{n}^{-3}}{8\mathrm{m}^{-2}\mathrm{n}^{-5}}\right)^0$

Rewrite each expression with Fractional Exponents & Simplify:

35. $\sqrt[3]{x}\ \sqrt[5]{y^2}$	**36.** $\sqrt{x+2}\ \sqrt[4]{(x+2)^9}$
37. $x^3\ \sqrt[5]{x^3}$	**38.** $(x+6)^4\ \sqrt[3]{x+6}$

Rewrite each expression with Radicals & Simplify:

39. $x^{5/3}$ =	**40.** $16^{\frac{7}{4}}$ =
41. $8(x+2)^{5/2}$ =	**42.** $(64x)^{3/2}$ =

SECTION 3: Linear Equations

43.

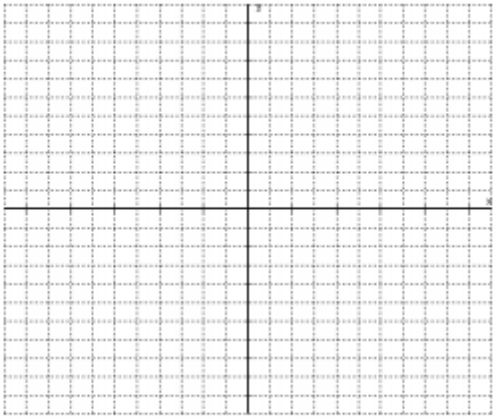

Graph $y = -\frac{2}{3}x + 3$

x-intercept = _____

y intercept = _____

slope = _____

44.

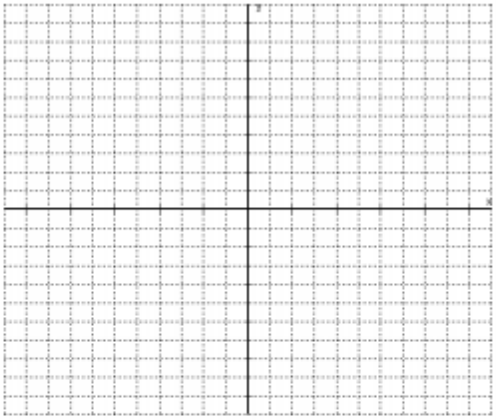

Graph $y = -3$

x-intercept = _____

y intercept = _____

slope = _____

45.

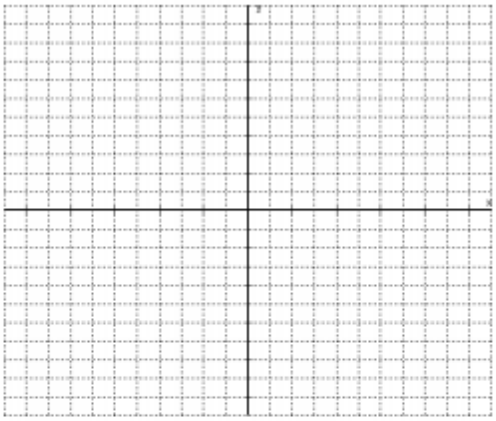

Graph $5x - 2y = 10$

x-intercept = _____

y intercept = _____

slope = _____

46.

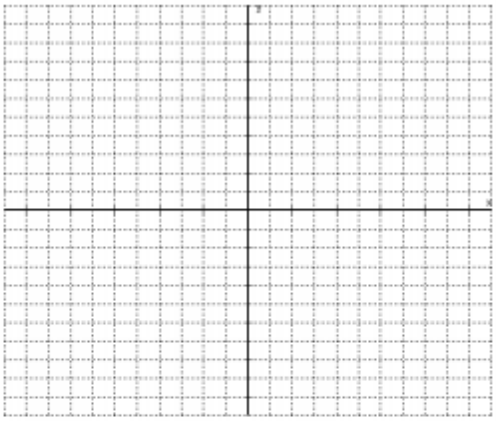

Graph $x = 4$

x-intercept = _____

y intercept = _____

slope = _____

Slopes and Equations $\boldsymbol{y - y_1 = m(x - x_1)}$

47. What is the slope of the line through M=(0, -3) and N=(2, -1)?

48. Write the equation of the line through M=(0, -3) and N=(2, -1) in point-slope form.

SECTION 4: Solving Systems of Equations

Circle your final answer. All work must be shown!

Use Elimination, Substitution or Graphing to solve:

49. $y = -\frac{3}{2}x - 4$ $y = -\frac{1}{2} + 1$	**50.** $y = -5x + 41$ $-2x = -14 - 2y$
51. $y = 3x + 6$ $-6x + 2y = 12$	**52.** $4x - y = -2$ $4x + 5y = 10$

53. Tickets for the school play are \$3 for students and \$5 for non-students. On opening night 937 tickets are sold and \$3943 is collected. How many tickets were sold to students? To non-students?

Extra Credit: In 1990 a 4-function calculator cost \$45. In 1995 a 4-function calculator cost \$5. Find the average rate of change in the cost of calculators in dollars per year.

Extra Credit:

Your school biology club is organizing a pancake breakfast to raise $400 for a trip to an aquarium. You decide to charge $2 for each child and $5 for each adult.

a) Write an equation to show the relationship between the number of people and the amount of money raised.

b) How many adult tickets would you have to sell in order to sell only adult tickets to raise the money for the trip?

c) How many child tickets would you have to sell in order to sell only child tickets to raise the money for the trip?

d)

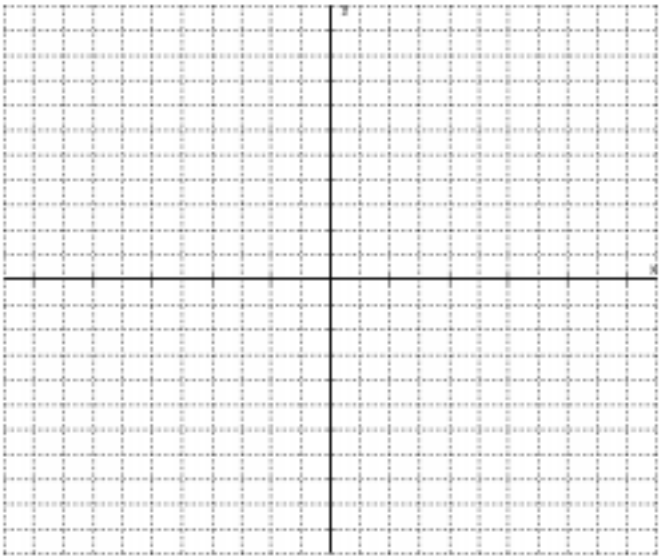

Graph the equation you came up with in part a.

e) How many adult tickets do you need to sell if you sold 45 child tickets?